5 數的基本組合(6—8)

姓名：

班別：　　日期：

我答對了：

0-3 題　4-6 題　7-9 題

數一數、填一填。

1

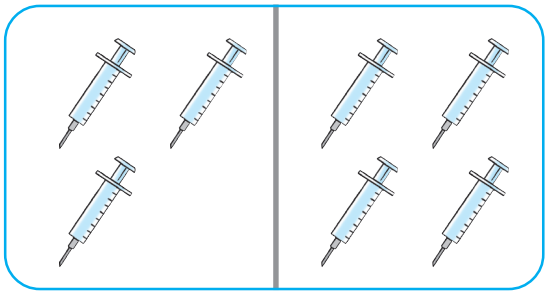

$3 + 4 =$ ☐

2

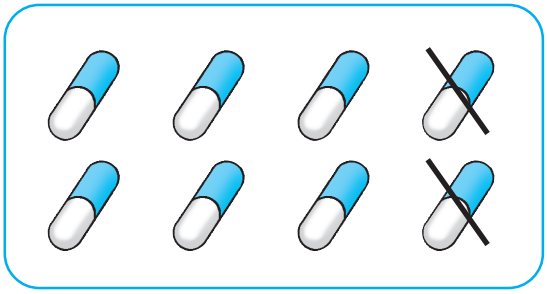

$8 - 2 =$ ☐

3

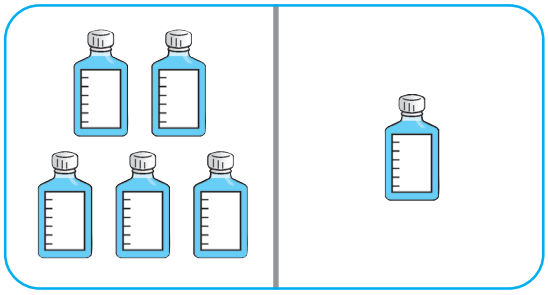

$5 +$ ☐ $=$ ☐

4

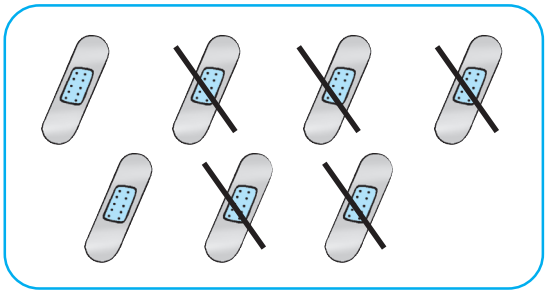

$7 -$ ☐ $=$ ☐

依圖意在空格內填上適當的數。

5

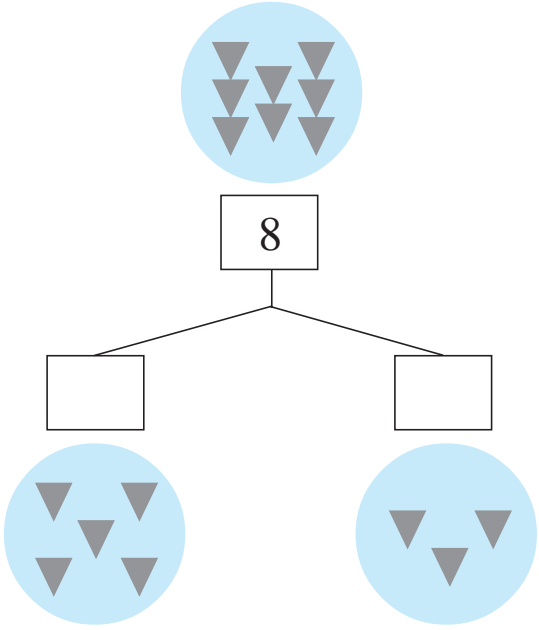

6

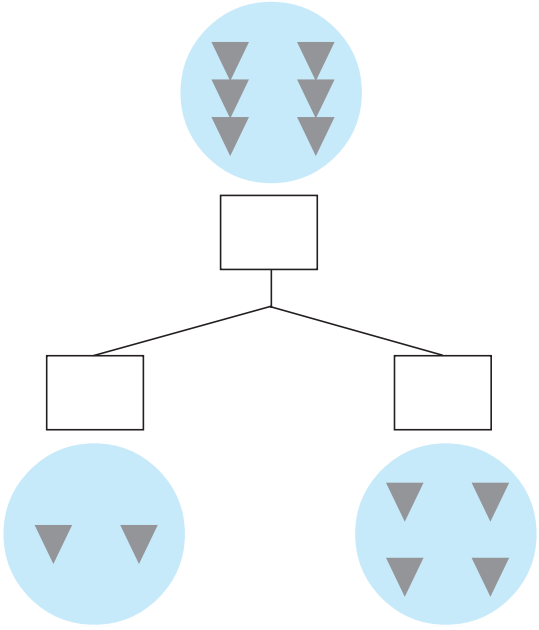

從貼紙頁中取出適量的昆蟲圖，依指示貼在空位內，然後填填看。

7 7 的基本組合

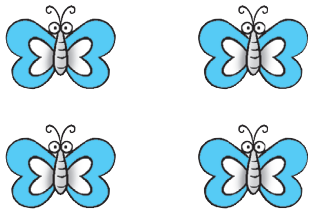

$4 + 3 = 7$

$7 - \square = 4$

8 8 的基本組合

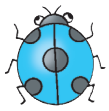

$1 + \square = 8$

$8 - 7 = \square$

9 6 的基本組合

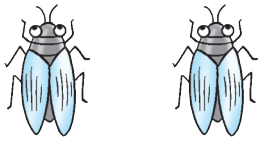

$\square + 4 = 6$

$6 - 4 = \square$