22 有趣的加法

姓名：

班別：　　日期：

我答對了：

0-2 題　3-4 題　5-7 題

看圖填寫算式。

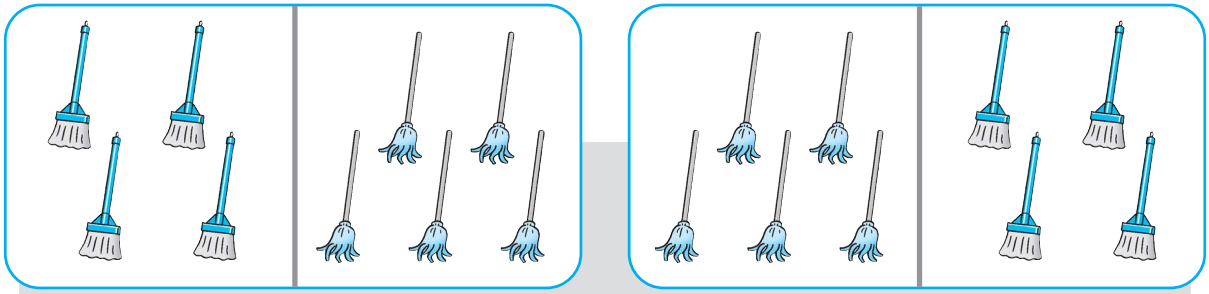

1

掃帚　地拖

$4 + 5 =$ 9　　$5 + 4 =$ 9

$4 + 5 =$ 5 $+$ 4

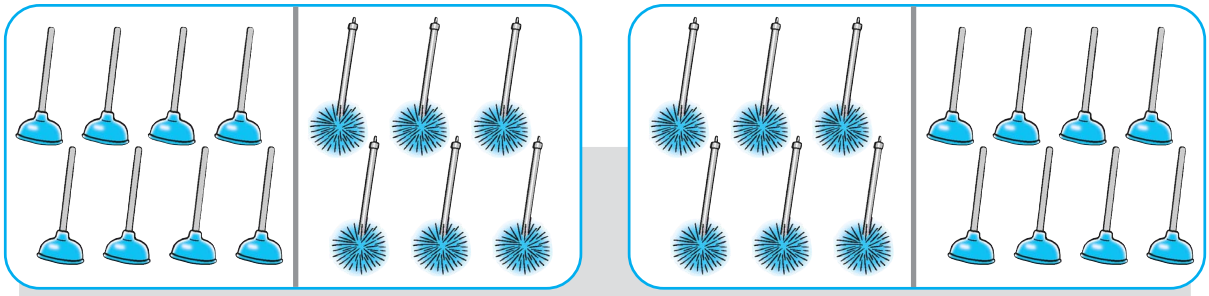

2

廁所泵　廁所刷

$8 + 6 =$ 14　　$6 + 8 =$ 14

$8 + 6 =$ 6 $+$ 8

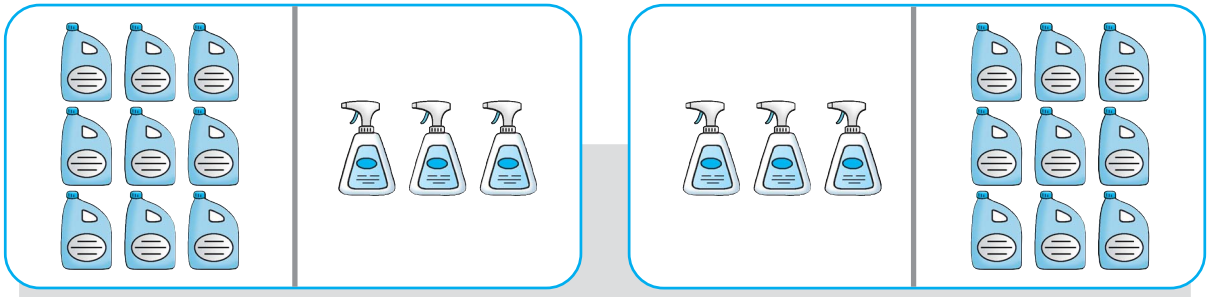

3

不同的清潔劑

$9 + 3 =$ 12　　$3 + 9 =$ 12

$9 + 3 =$ 3 $+$ 9

填一填、算一算。

例如：

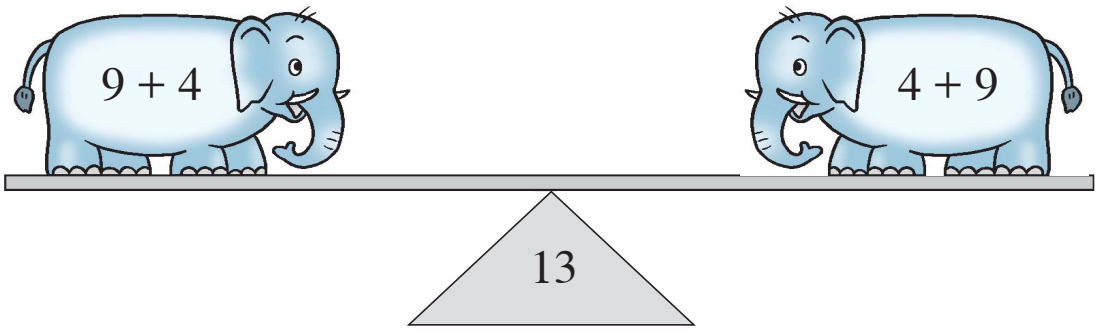

4

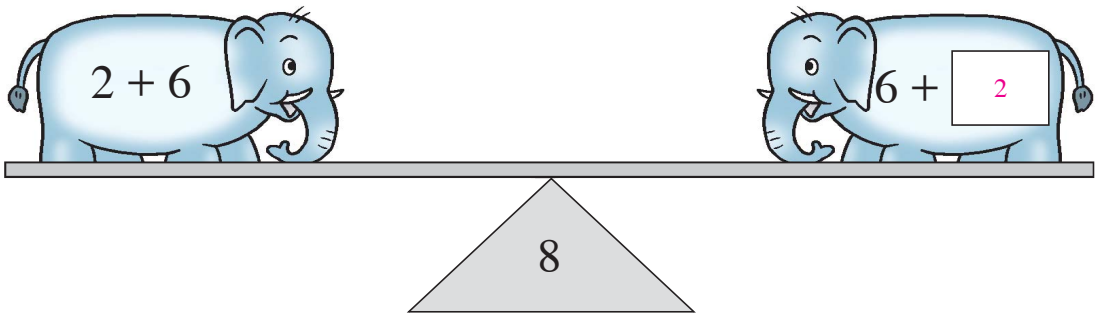

5

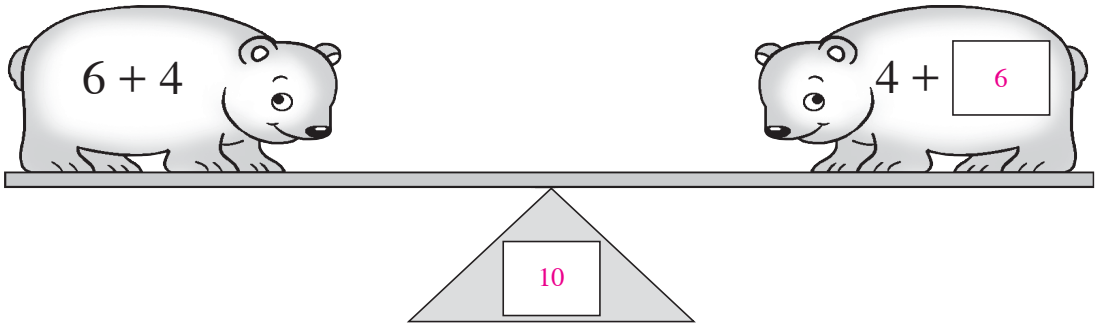

6

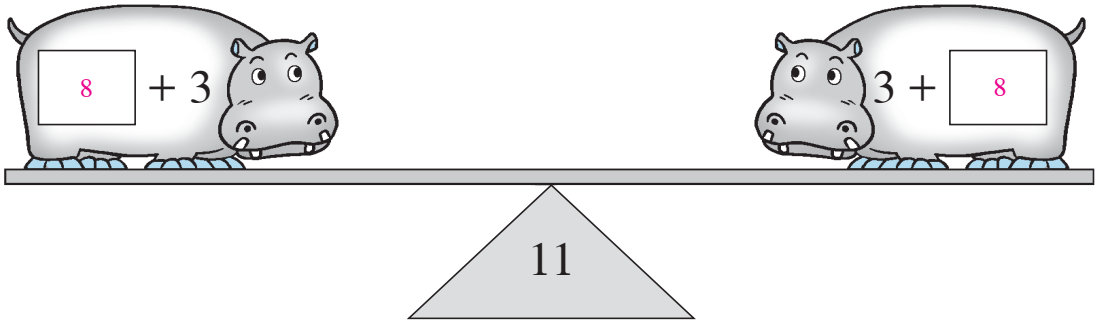

7

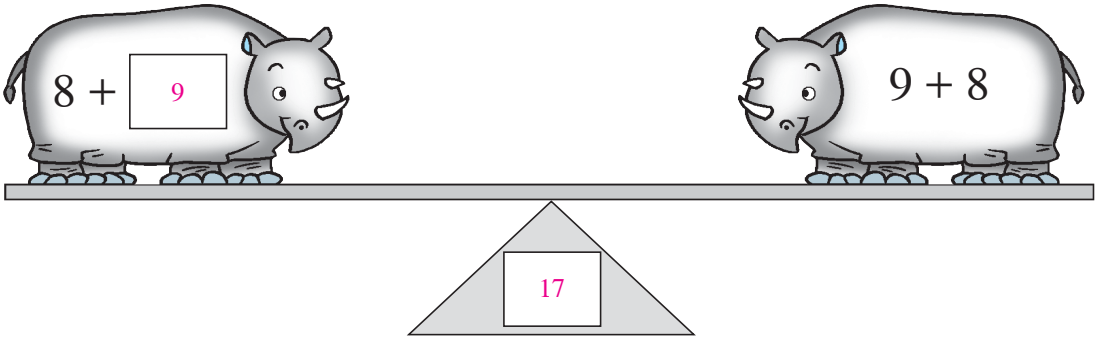