21 18 以內的減法

姓名：＿＿＿＿＿＿＿＿＿＿

班別：＿＿＿＿　日期：＿＿＿＿

我答對了：

0-3 題　4-6 題　7-8 題

看圖算一算。

1

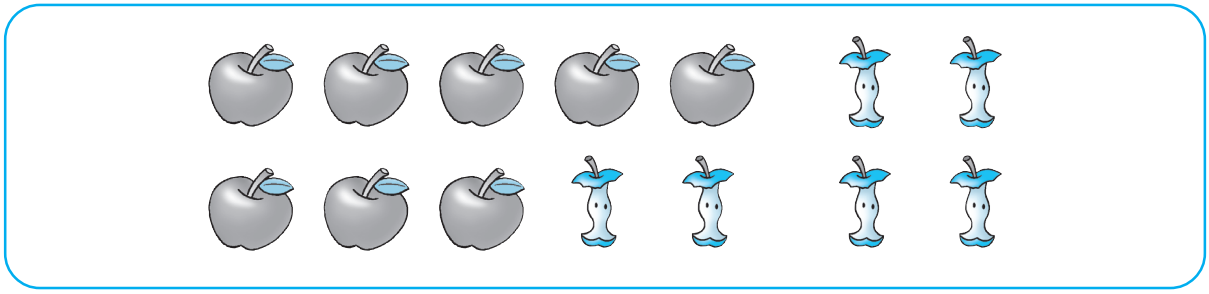

還有 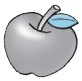 ：14 − 6 = ☐

2

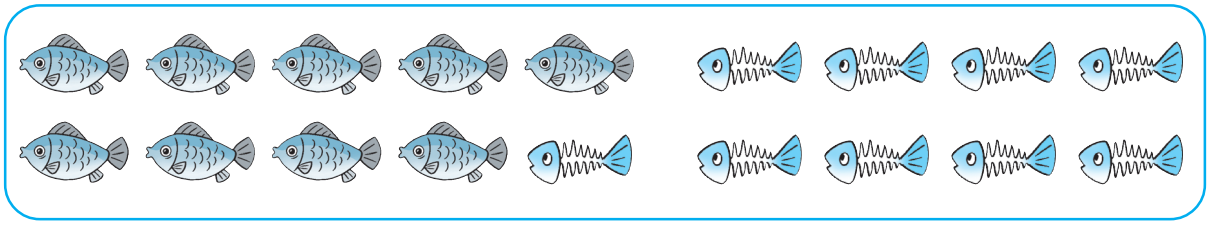

還有 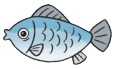 ：18 − 9 = ☐

3

還有 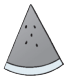 ：

12 − 7 = ☐

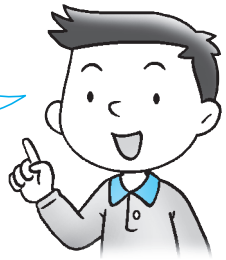

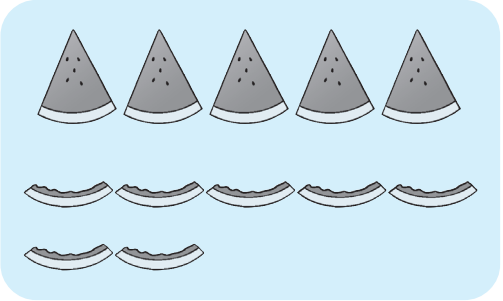

4

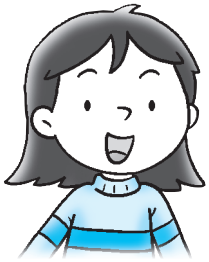

還有 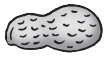 ：

15 − 8 = ☐

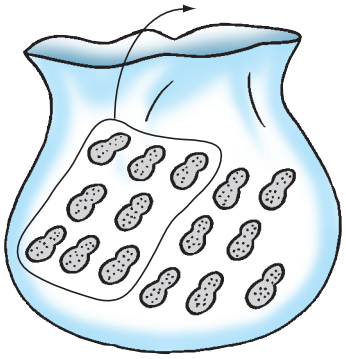

5

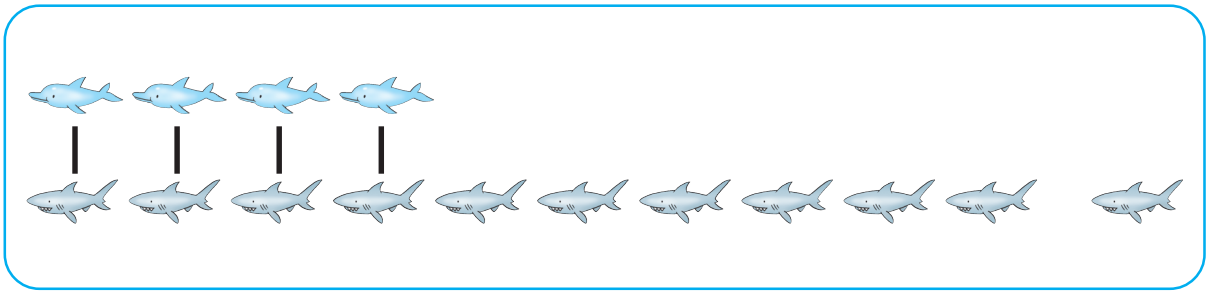

比 少：11 − 4 = ☐

6

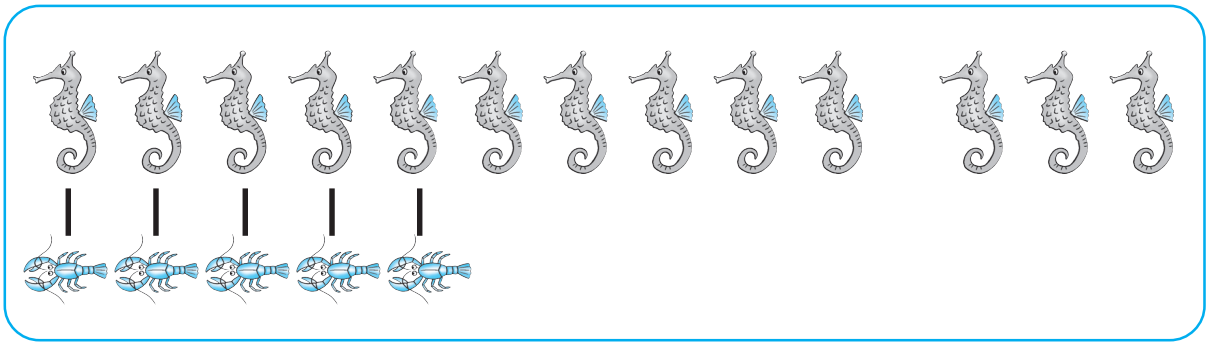

比 多：☐ − ☐ = ☐

填填看。

7

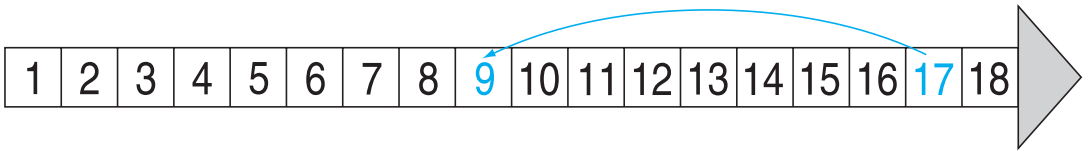

17 − ☐ = ☐

8

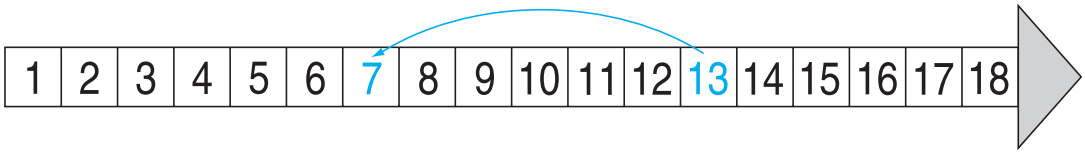

☐ − ☐ = ☐